NOM: ..... DATA: .....

1 Relaciona:

1 DESENA	1 UNITAT

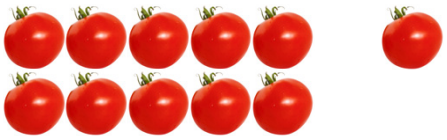

1 DESENA	4 UNITATS

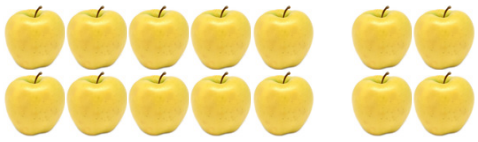

1 DESENA	3 UNITATS

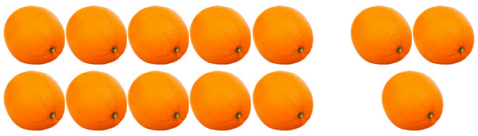

13 — catorze

14 — onze

11 — tretze

2 Compta:

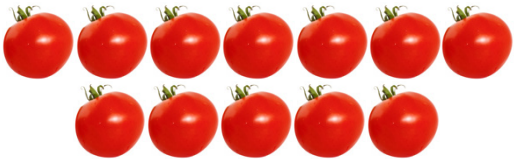

→ Hi ha ☐ tomàquets.

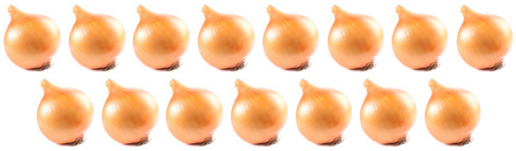

→ Hi ha ☐ cebes.

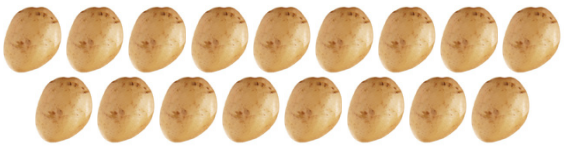

→ Hi ha ☐ patates.

- Ara, ressegueix les desenes de:

12 15 17